Name: _____ Score: _____

## Morning Math

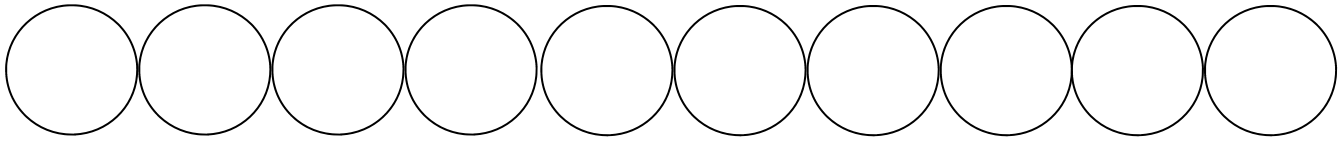

Please write the numbers from 161 to 170. Color the number that is one more than 166 blue.

Penny has $1.28. Her dad gave her $1.39. How much money does Penny have altogether?
*Please circle the clue words.*
Please write and solve this problem.

Penny has _____ all together.

Please color to show:

- 7 kids like grapes.
- 2 kids like cherries.
- 9 kids like apples.

| | | | | | | | | | | |
|---|---|---|---|---|---|---|---|---|---|---|
| grapes | | | | | | | | | | |
| cherries | | | | | | | | | | |
| apples | | | | | | | | | | |

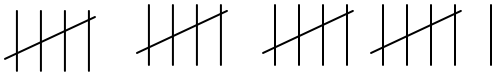

Count the tally marks.

There are _____ tally marks.

- Use > or < to make the number sentence true.

130 ◯ 126

60¢
+ 20¢

84
+ 28

11
− 7

54
− 26


©2007, 2011EducationCreations

Name: _____ Score: _____

## Homework Math

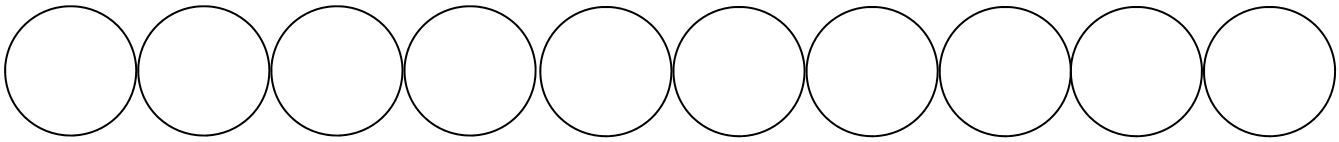

Please write the numbers from 161 to 170. Color the number that is one more than 162 yellow.

Andy has $1.63. His brother gives him $1.18. How much money does Andy have in all?
*Please circle the clue words.*
Please write and solve this problem.

Andy has _____ in all.

Please color to show:

- 10 kids like blue.
- 3 kids like yellow.
- 6 kids like green.

| | | | | | | | | | | |
|---|---|---|---|---|---|---|---|---|---|---|
| blue | | | | | | | | | | |
| yellow | | | | | | | | | | |
| green | | | | | | | | | | |

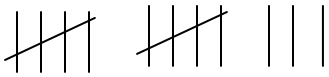

Count the tally marks.

There are _____ tally marks.

- Use > or < to make the number sentence true.

104 ◯ 115

50¢
+ 27¢

54
+ 39

10
− 8

56
− 27



©2007, 2011EducationCreations

Name: _____ Score: _____

# Morning Math

Today is: _____

## How much?

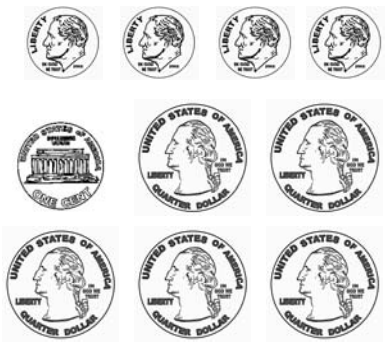

$ _____

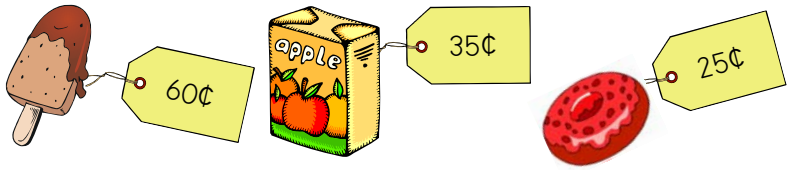

Matt has 5 dimes and 2 nickels. Which item costs that amount of money?

○ ○ ○

## Time:

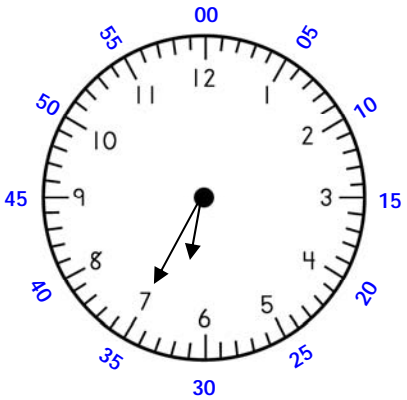


_____

## How many sides?

_____

## How many angles?

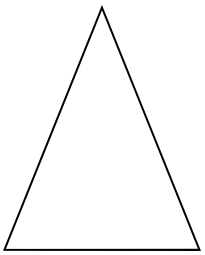

_____

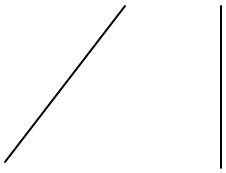

Circle the vertical line:

_____

Brad has 59¢. Which coins can you use to make 59¢? Draw the coins. Use at least two different coin values.

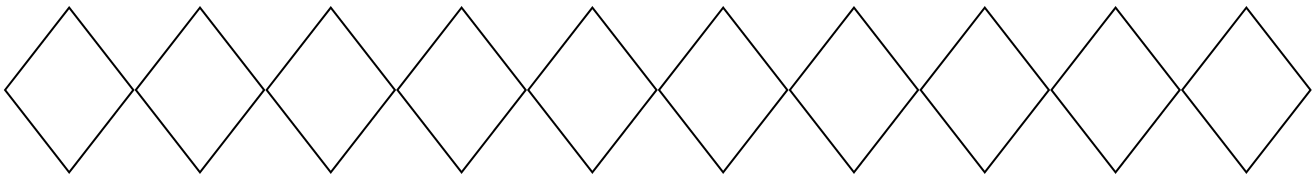

- Please write the numbers from 151 to 160. Color even numbers blue.

©2007, 2011EducationCreations

Name: _____ Score: _____

# Homework Math

## How much?

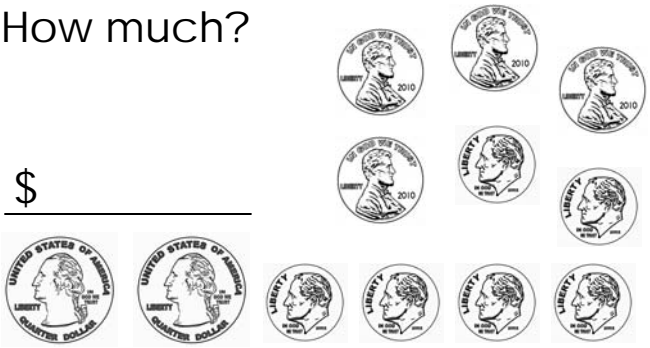

$ _____

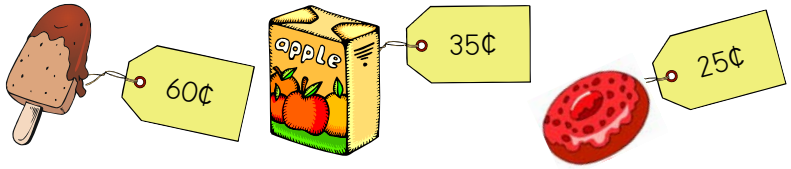

Ken has 7 nickels. What item costs that amount?

○ ○ ○

## Time:

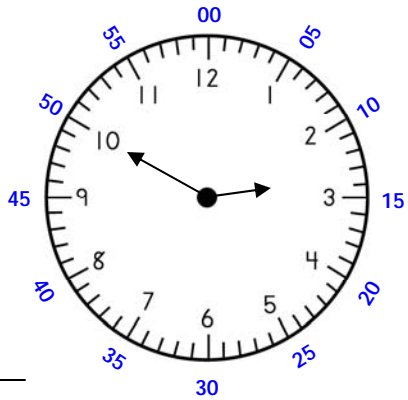


_____

## How many sides?

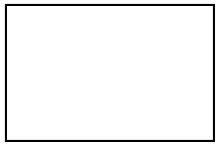

_____

## How many angles?

_____

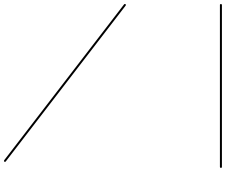

Circle the horizontal line:

_____

Greg has 47¢. Use the highest valued coins to show this amount.

28 + 10 = _____

12 - 3 = _____

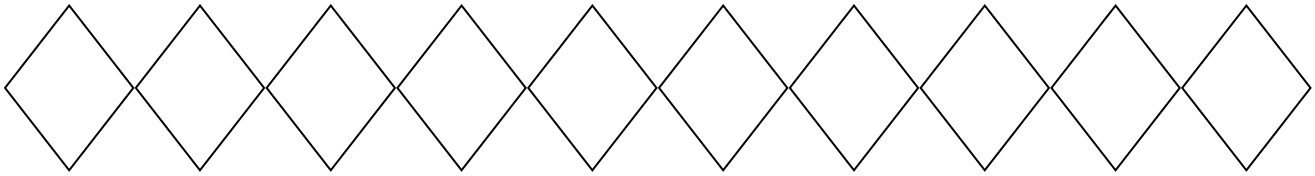

- Write the numbers from 151 to 160. Color the odd numbers green.

©2007, 2011EducationCreations

Name: _____ Score: _____

## Morning Math

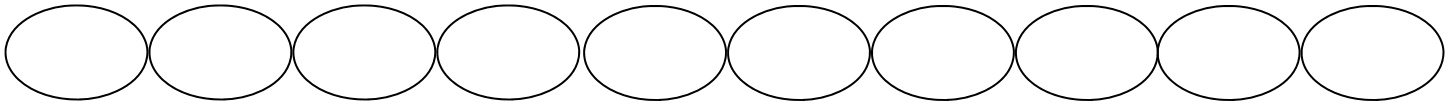

Please count backward by 10's starting at 100.

Jill has 22 white rocks, 12 brown rocks, 13 red rocks, and 12 blue rocks. How many rocks does Jill have altogether?
*Please circle the clue words.*
Please write and solve this problem.

Jill has _____ rocks altogether.

Please answer:

- Which month had the most snowy days?

_____

- Which month had the least snowy days?

_____

- How many more snowy days were there in January than November?

_____

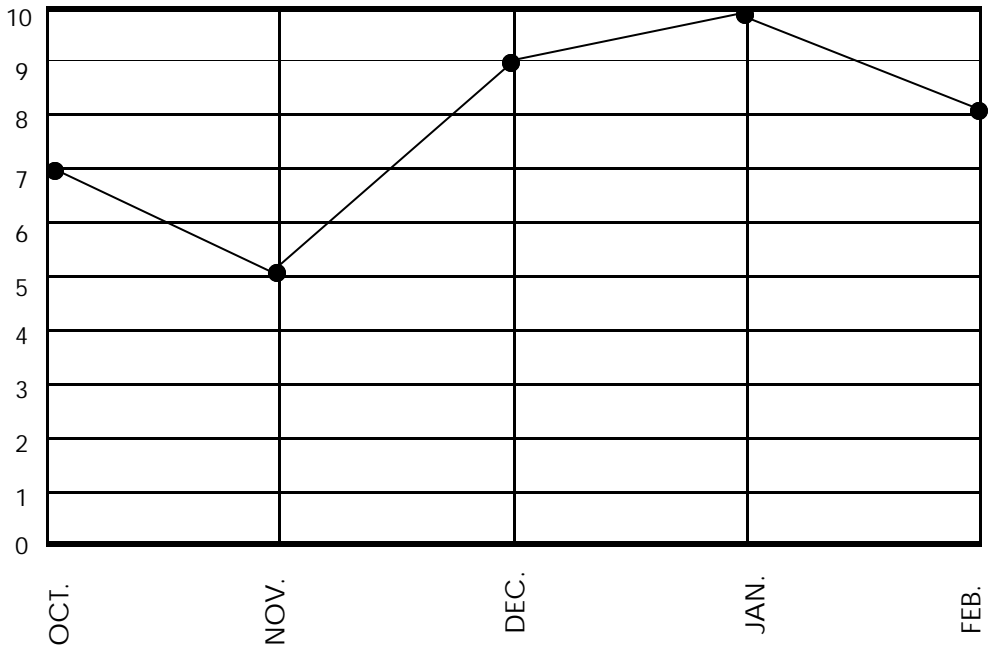


| | | | |
|---|---|---|---|
| 86¢<br>+ 18¢ | 73<br>+ 47 | 8<br>− 4 | 15<br>− 9 |


©2007, 2011EducationCreations

Name: _____ Score: _____

# Homework Math

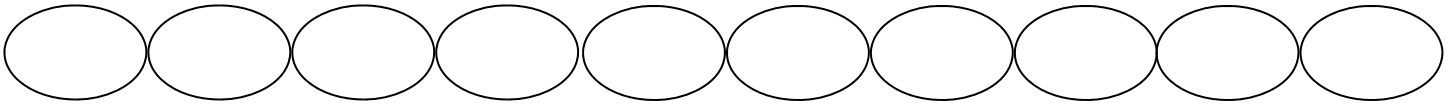

Please count by 5's starting at 20.

Mr. Young rides his bike a lot. On Monday, he rode it 9 miles, on Tuesday, he rode it 11 miles, and on Wednesday, he rode it 13 miles. How many miles did Mr. Young ride his bike in all?
*Please circle the clue words.*
Please write and solve this problem.

Mr. Young rode his bike _____ miles in all.

Please answer:

- How many hotdogs were sold in October?

_____

- Which month had the least hotdogs sold?

_____

- How many more hotdogs were sold in January than in December?

_____

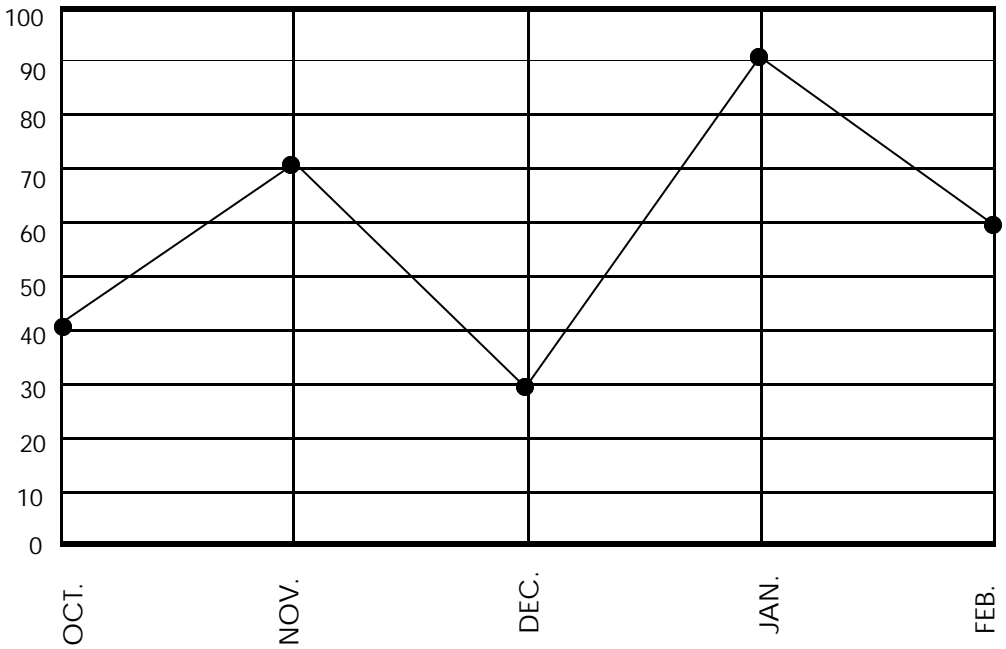


| | | | |
|---|---|---|---|
| 30¢<br>+ 50¢ | 66<br>+ 19 | 9<br>− 3 | 10<br>− 6 |


©2007, 2011EducationCreations

Name: _____ Score: _____

# Morning Math

Today is: _____

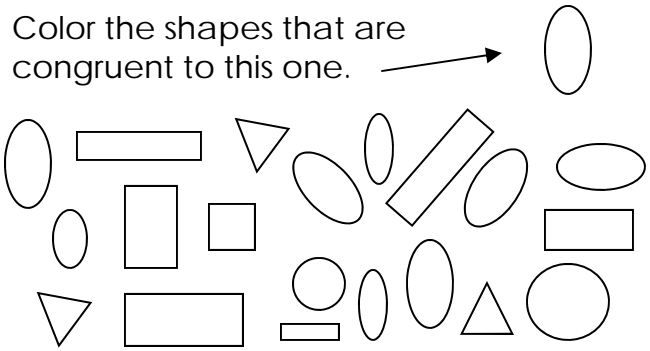

Color the shapes that are congruent to this one.

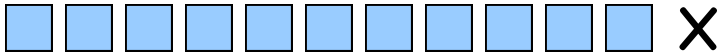

- Circle the second square from the **X**.
- Put an "E" inside the eleventh square from the **X**.

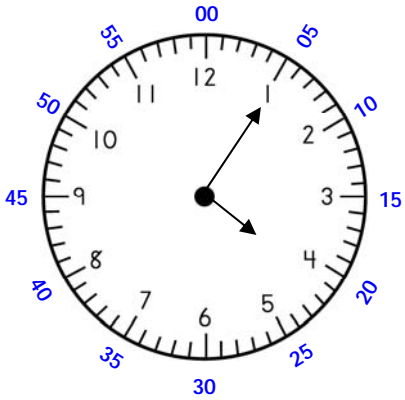

Time:

_____

Write the numbers your teacher reads to you:

A: _____ B: _____

Which number is in the ones place?

512 _____

Which number is in the hundreds place?

374 _____

Divide the square into three equal pieces. Shade one-third.

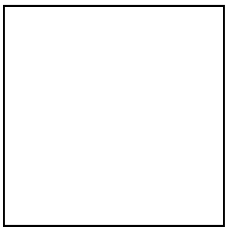

- Write the numbers backward beginning with 60.

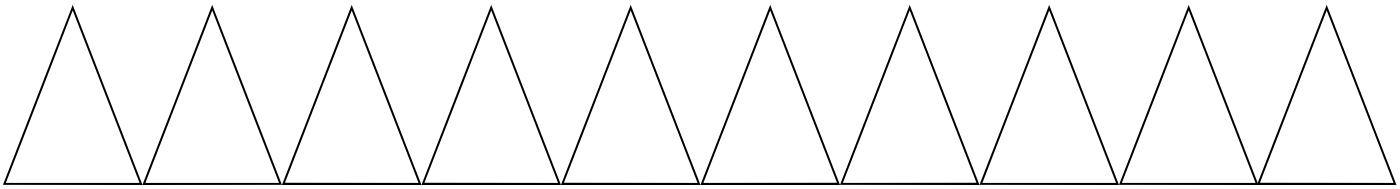



©2007, 2011EducationCreations

Name: _____ Score: _____

# Homework Math

Today is: _____

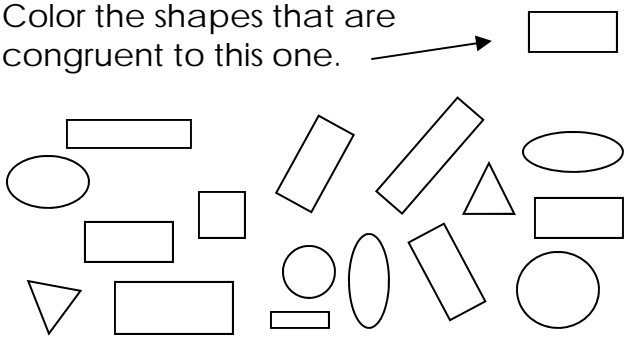

Color the shapes that are congruent to this one.

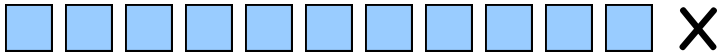

- Circle the third square from the **X**.
- Put an "E" inside the eighth square from the **X**.

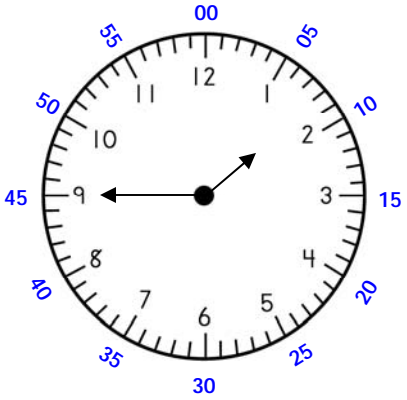

Time:

_____

Use > or < to make each number sentence true.

60 ◯ 80

121 ◯ 106

Which number is in the hundreds place?

503 _____

Which number is in the ones place?

628 _____

Divide the square into three equal pieces. Shade two-thirds.

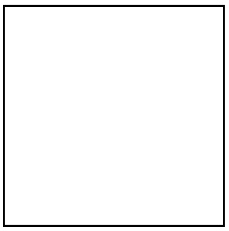

- Write the numbers backward beginning with 30.

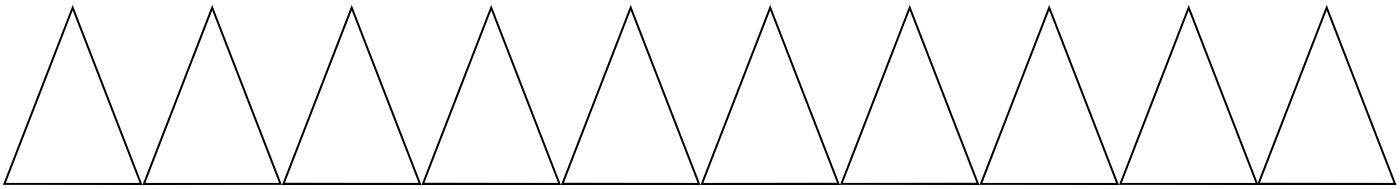



©2007, 2011EducationCreations

Name: _____ Score: _____

# Morning Math

Today is: _____

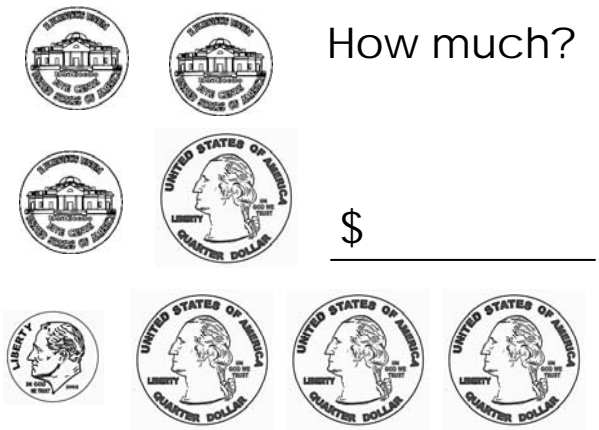

How much?

$ _____

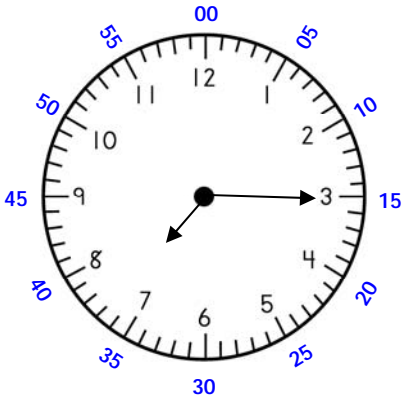


What time is it?

_____

Use >, <, or =:

11 − 2 ◯ 12 − 3

| | |
|---|---|
| 78<br>+ 33 | 46<br>- 25 |

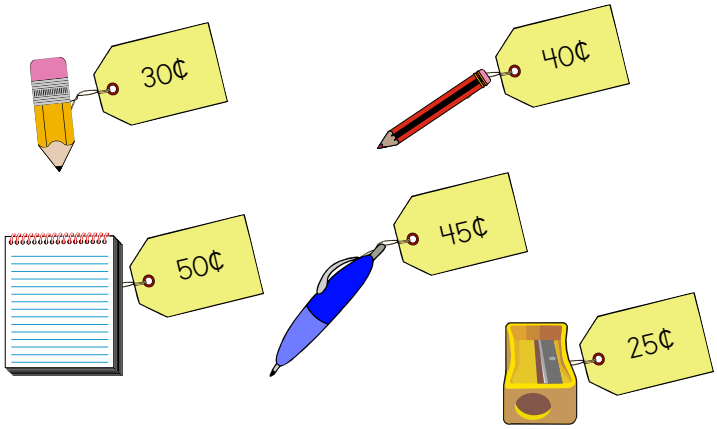

Ann has 38¢. Draw a circle around each item that she **could** buy.

Put a "T" in the fourth box from the X. Color the eighth box from the **G** yellow.

**X** ☐ ☐ ☐ ☐ ☐ ☐ ☐ ☐ ☐ ☐ ☐ ☐ ☐ ☐ ☐ G

Draw a congruent line.



©2007, 2011EducationCreations

Name: _____ Score: _____

# Homework Math

Today is: _____

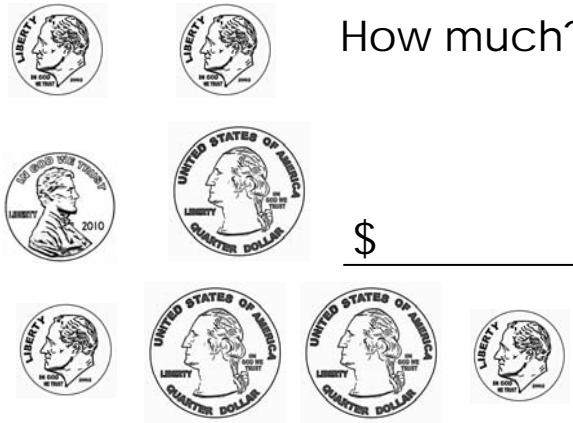

How much?

$ _____

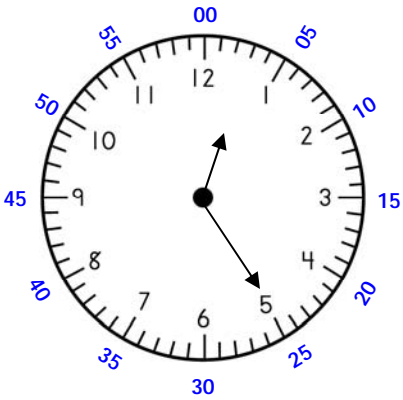


What time is it?

_____

Use >, <, or =:

13 − 7 ◯ 8 − 3

| | |
|---|---|
| 68<br>+ 37<br>_____ | 46<br>- 18<br>_____ |

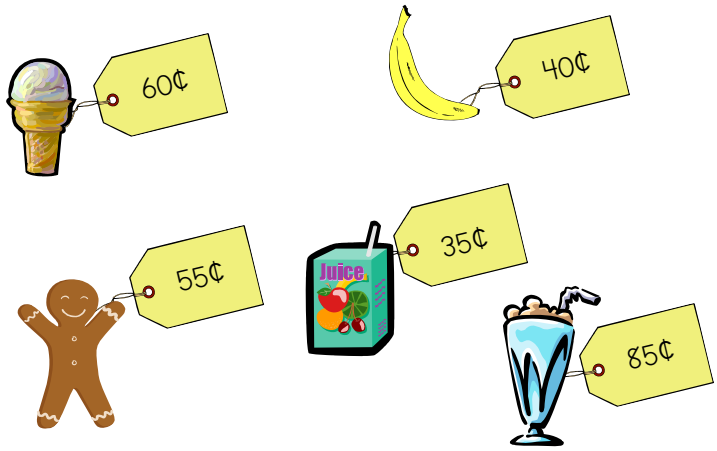

Jan has 56¢. Draw a circle around each item that she **could** buy.

Put a "M" in the tenth box from the X. Color the third box from the **G** yellow.

**X** ☐ ☐ ☐ ☐ ☐ ☐ ☐ ☐ ☐ ☐ ☐ ☐ ☐ ☐ ☐ G

Draw a congruent line.



©2007, 2011EducationCreations