Name: Score:

Fraction Identification

Write the fraction for the shaded part. Simplify if possible.

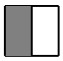 = _____

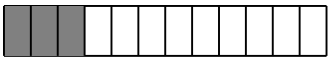 = _____

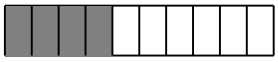 = _____

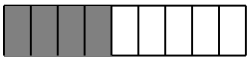 = _____

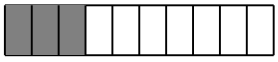 = _____

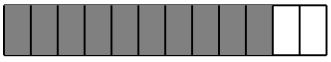 = _____

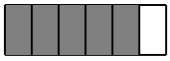 = _____

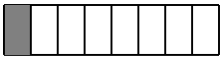 = _____

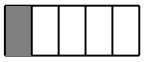 = _____

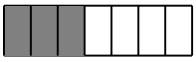 = _____

Name: Score:

Fraction Identification

Write the fraction for the shaded part. Simplify if possible.

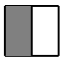 = $\frac{1}{2}$

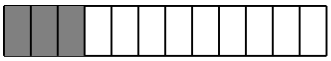 = $\frac{1}{4}$

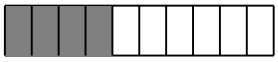 = $\frac{2}{5}$

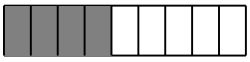 = $\frac{4}{9}$

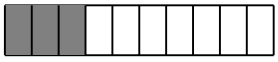 = $\frac{3}{10}$

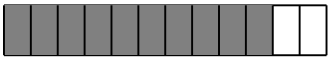 = $\frac{5}{6}$

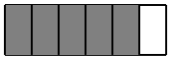 = $\frac{5}{6}$

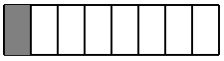 = $\frac{1}{8}$

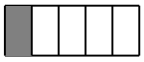 = $\frac{1}{5}$

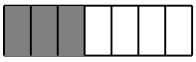 = $\frac{3}{7}$