Name: _____ Score: _____

Morning Math

Today is: _____

Please finish:

23, 25, 27, 29, 31, 33, 35, 37, 39, 41

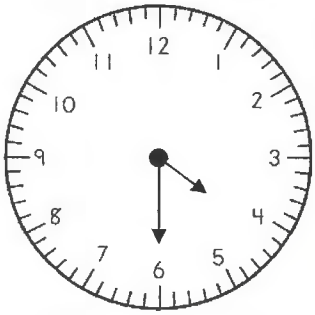

What is the time?

4:30

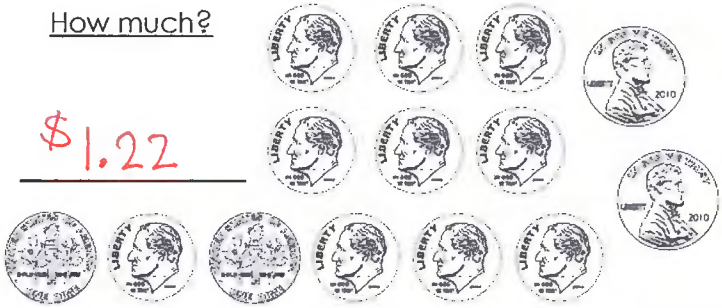

How much?

$1.22

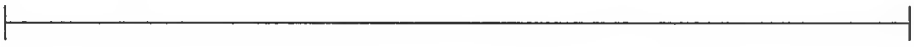

Please measure the line to the nearest inch.

5 in.

Please circle the greatest number.

273 254 225

Use >, <, or =.

24 > 6 + 5 + 7 + 5 (23)

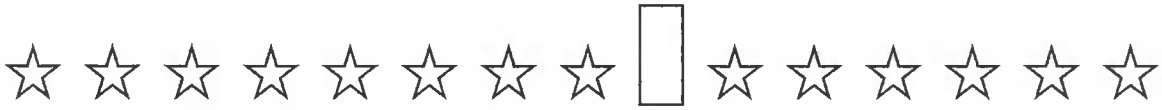

How many stars are to the left of the rectangle?

8

Please solve.

49	274	85	546
+ 30	+ 225	− 24	− 124
79	499	61	422

Please write the numbers from 101 to 110. Color the odd numbers yellow.

101 102 103 104 105 106 107 108 109 110

©2007,2011EducationCreations

Name: _____ Score: _____

Homework Math

Today is: _____

Please finish:

24, 26, 28, 30, 32, 34, 36, 38, 40, 42

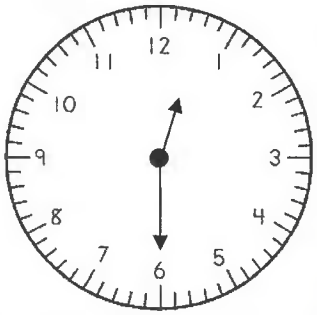

What is the time?

12:30

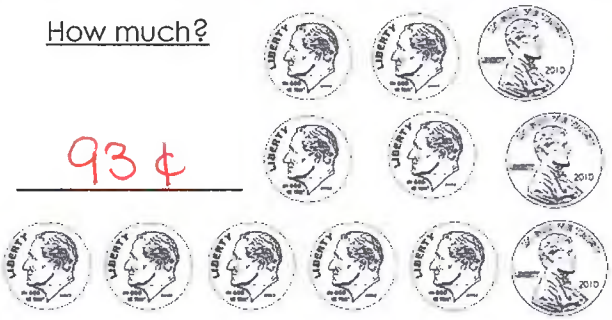

How much?

93 ¢

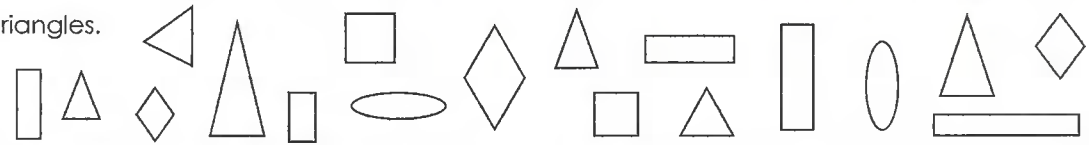

Please count the triangles.

6

Please circle the greatest number.

158 161 165

Use >, <, or =.

19 = 4 + 7 + 3 + 5 (19)

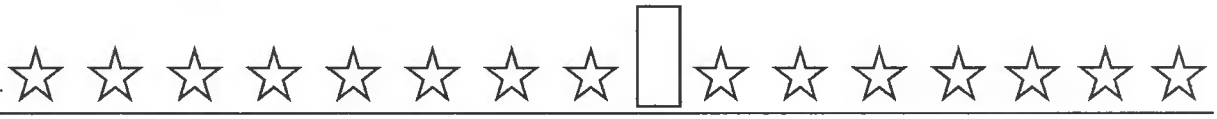

How many stars are to the right of the rectangle?

7

Please solve.

33	165	57	487
+ 25	+ 521	− 15	− 232
58	686	42	255

Please write the numbers from 101 to 110. Draw an X through the number that comes after 103.

101 102 103 ~~104~~ 105 106 107 108 109 110

©2007,2011EducationCreations

Name: _____ Score: _____

Morning Math

Today is: _____

Please finish:

29, 28, 27, 26, 25, 24, 23, 22, 21, 20

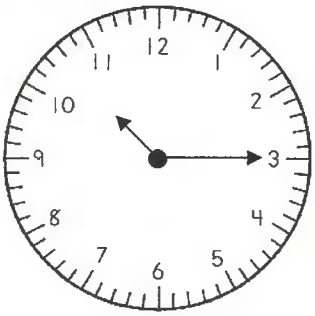

What is the time?

10:15

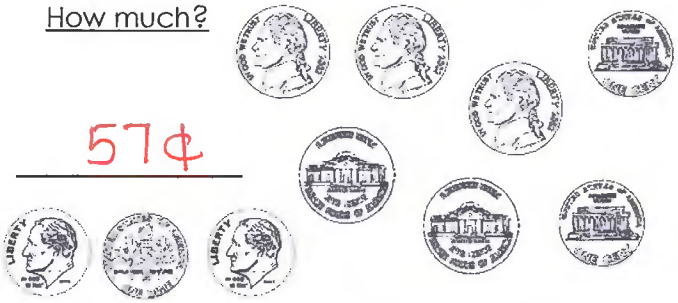

How much?

57¢

Write the missing day of the week.

Monday, Tuesday, Wednesday, Thursday, Friday, Saturday, Sunday

Please circle the odd number.

400 403

Use >, <, or =.

20 > 5 + 5 + 6 + 5 − 3 (18)

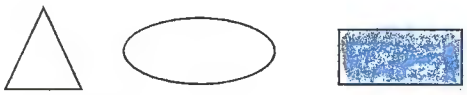

Please color the rectangle blue.

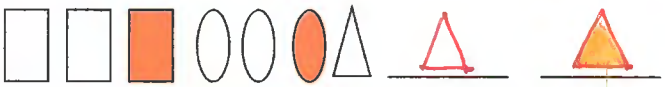

What comes next?

Please solve.

56	374	65	476
+ 13	+ 123	− 12	− 262
69	497	53	214

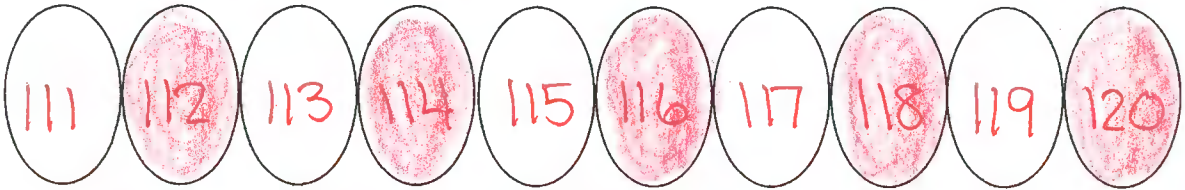

Please write the numbers from 111 to 120. Please color the even numbers red.

©2007,2011EducationCreations

Name: _____ Score: _____

Homework Math

Today is: _____

Please finish:

24, 23, 22, 21, 20, 19, 18, 17, 16, 15

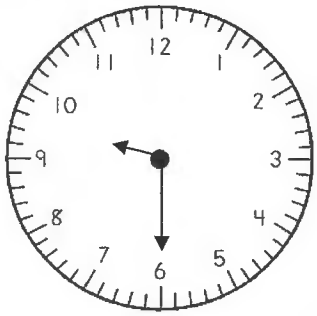

What is the time?

9:30

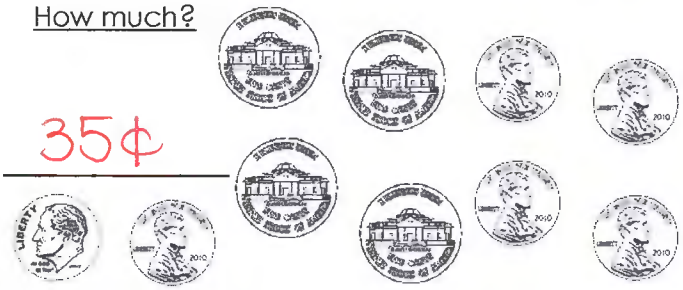

How much?

35¢

Write the missing day of the week.

Monday, Tuesday, Wednesday, Thursday, Friday, Saturday, Sunday

Please circle the least number.

221 204 215

Use >, <, or =.

22 < 6 + 6 + 6 + 6 (24)

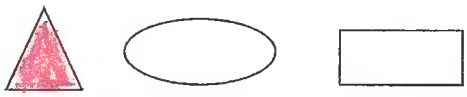

Please color the triangle red.

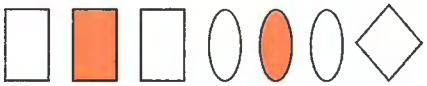

What comes next?

Please solve.

28	443	39	558
+ 21	+ 316	− 12	− 145
49	759	27	413

Please write the numbers from 111 to 120. Draw an X through the number that comes between 116 and 118.

111 112 113 114 115 116 ~~117~~ 118 119 120

©2007,2011EducationCreations

Name: _____ Score: _____

Morning Math

Today is: _____

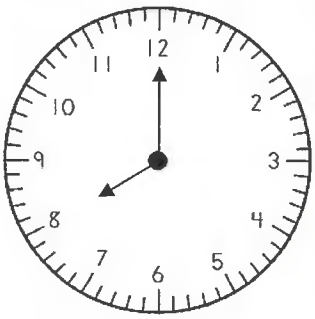

What is the time?

8:00

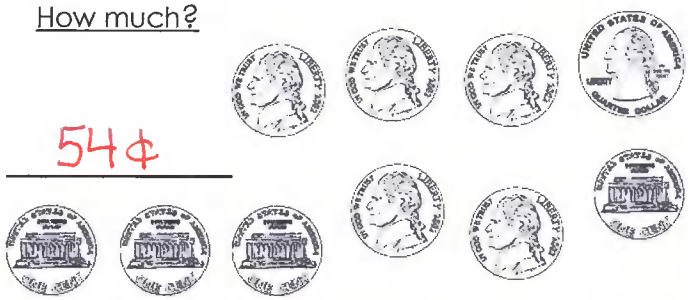

How much?

54¢

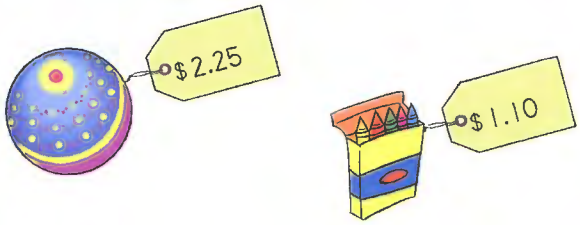

How much would the ball and crayons cost altogether?
Please write and solve the problem.

$ 2.25
+ 1.10
$ 3.35

Please solve.

$\boxed{6}$ + 8 = 14

14
- 8
6

Use >, <, or =.

16 > 3 + 5 + 9 + 1 − 6

12

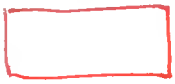

Please draw a rectangle.

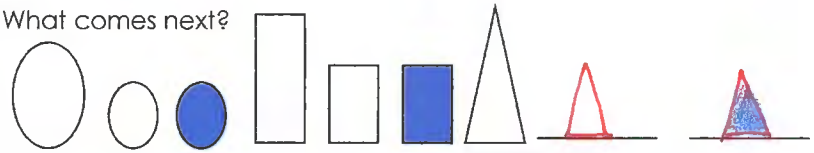

What comes next?

Please solve.

41	255	75	845
+ 17	+ 231	− 54	− 123
58	486	21	722

Please write the numbers from 121 to 130. Color the number that comes after 127 red.

121 122 123 124 125 126 127 128 129 130

©2007,2011EducationCreations

Name: _____ Score: _____

Morning Math

Today is: _____

How much?

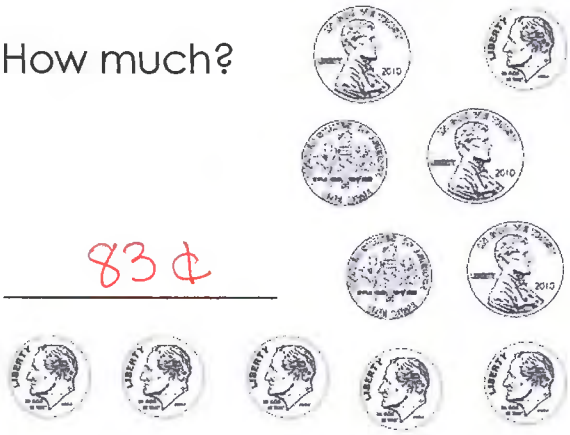

83 ¢

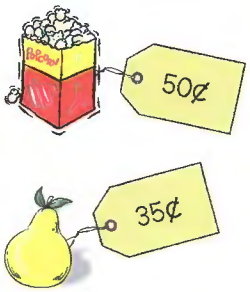

How much is the popcorn and pear in all?

50 ¢
+35
85 ¢

Time:

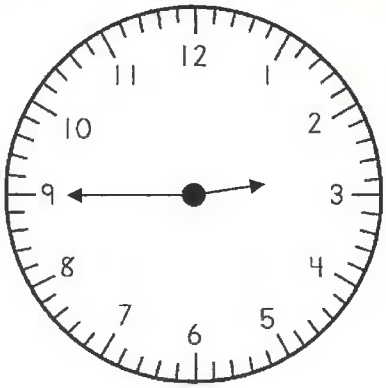

2:45

How many sides?

4

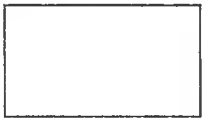

How many angles?

4

Measure the line to the nearest inch.

4 in.

How many pennies are in a quarter?

25 pennies are in a quarter.

- Write the numbers from 131 to 140. Color the odd numbers red.

131	132	133	134	135	136	137	138	139	140

©2007, 2011EducationCreations

Name: _____ Score: _____

Homework Math

Today is: _____

How much?

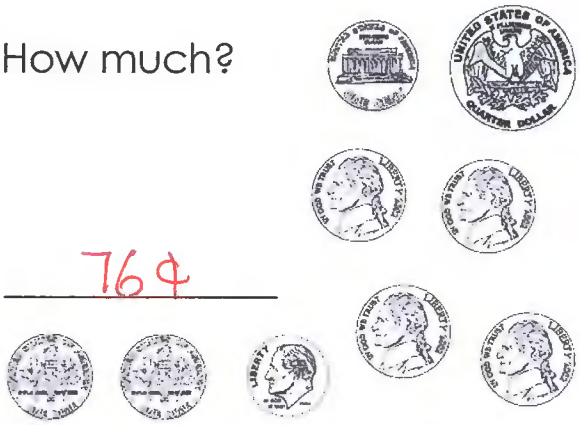

76¢

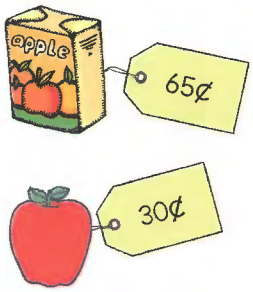

How much is the juice and apple in all?

65¢
+ 30¢
95¢

Time:

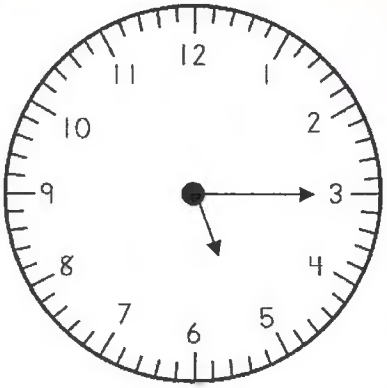

5:15

How many sides?

4

How many angles?

4

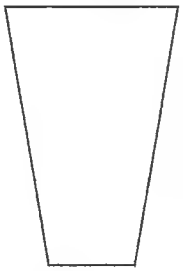

Draw a triangle.

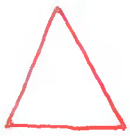

Draw a diamond.

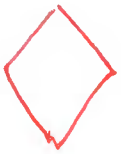

How many pennies are in two dimes?

20 pennies are in two dimes.

- Write the numbers from 131 to 140. Color the even numbers blue.

131	132	133	134	135	136	137	138	139	140

©2007, 2011EducationCreations

Name: _____ Score: _____

Morning Math

Today is: _____

Please count by 2's.

2 4 6 8 10 12 14 16 18 20

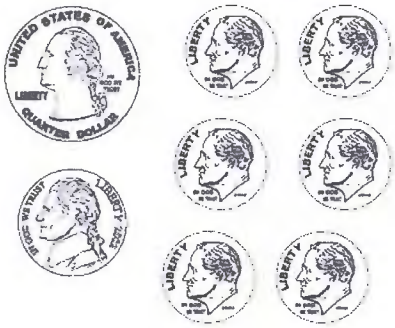

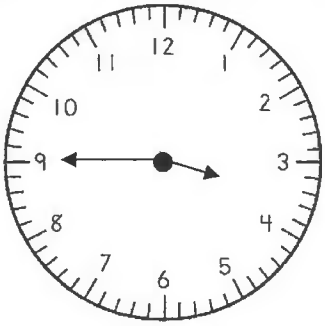

How much?

90¢

What time is it?

3:45

Millie has 8 dolls. She receives 5 more dolls. How many dolls does she have altogether?
Please circle the clue words.
Please write and solve the problem.

8 dolls
+ 5 dolls
13

Millie has 13 dolls altogether.

Please write the numbers represented.

8 groups of ten + 6 ones = 86

4 groups of ten + 2 ones = 42

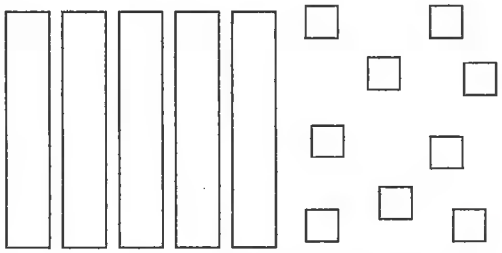

Please write the number represented.

59

9 + 6 = 15	12¢ + 25¢ = 37¢
12 − 7 = 5	13 − 9 = 4

©2007, 2011EducationCreations

Name: _____ Score: _____

Homework Math

Today is: _____

Please count by 2's.

2 4 6 8 10 12 14 16 18 20

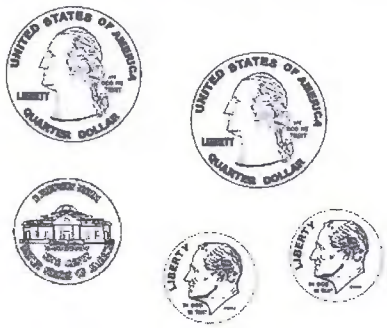

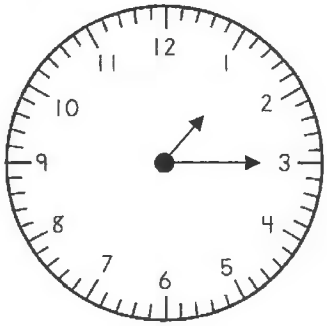

How much?

75¢

What time is it?

1:15

12 boys are in the pool. 3 boys went home. How many boys are left in the pool now?
Please circle the clue words.
Please write and solve the problem.

$$\begin{array}{r} 12 \\ -\ 3 \\ \hline 9 \end{array}$$

9 boys are left in the pool.

Please write the numbers represented.

3 groups of ten + 9 ones = 39

6 groups of ten + 5 ones = 65

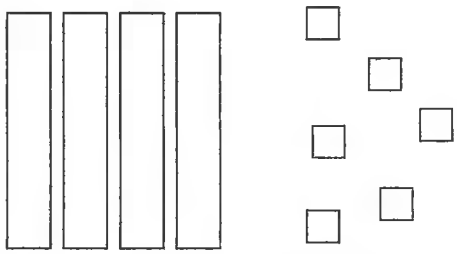

Please write the number represented.

46

$$\begin{array}{r} 8 \\ +\ 5 \\ \hline 13 \end{array} \qquad \begin{array}{r} 35¢ \\ +\ 22¢ \\ \hline 57¢ \end{array} \qquad \begin{array}{r} 13 \\ -\ 6 \\ \hline 7 \end{array} \qquad \begin{array}{r} 10 \\ -\ 6 \\ \hline 4 \end{array}$$

©2007, 2011EducationCreations

Name: _____ Score: _____

Morning Math

Today is: _____

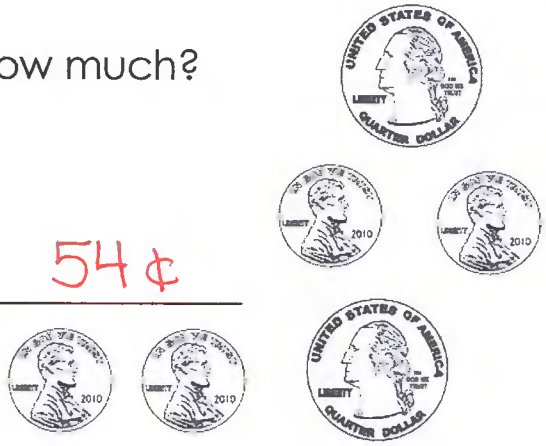

How much?

54 ¢

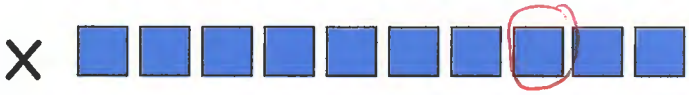

Circle the eighth square from the **X**.

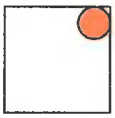

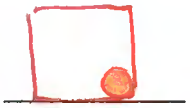

What comes next if this object is rotated once to the right?

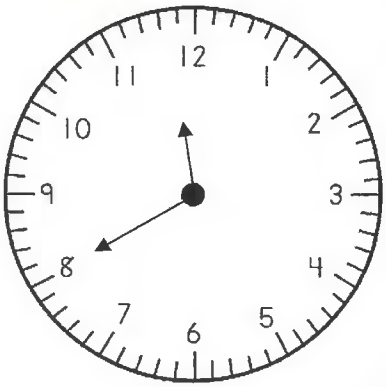

Time:

11:40

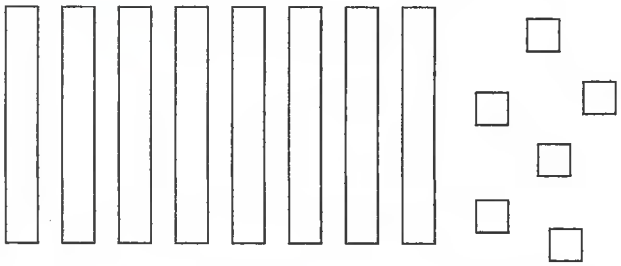

Write the numbers your teacher reads to you:

varied

A: _____ B: _____

Tens: 8 Ones: 6

Shade one-fourth:

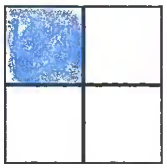

- Write the numbers from 141 to 150. Color all numbers that come before 146 blue.

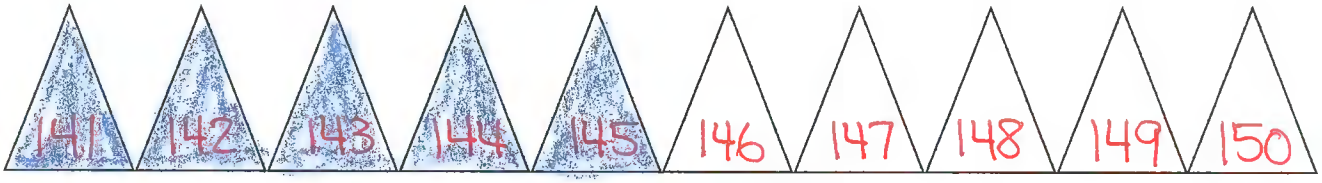

©2007, 2011EducationCreations

Name: _____ Score: _____

Homework Math

Today is: _____

How much?

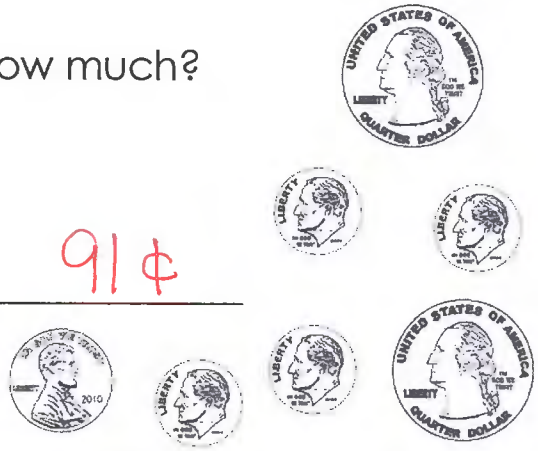

91 ¢

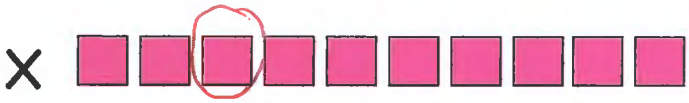

Circle the third square from the **X**.

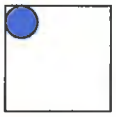

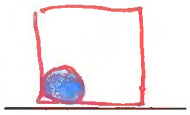

What comes next if this object is rotated once to the left?

Time:

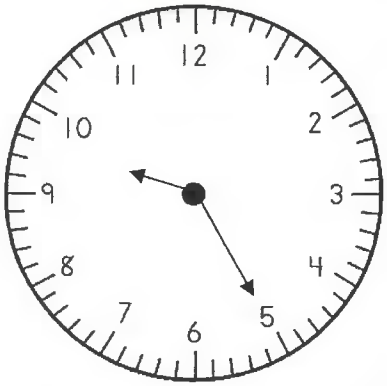

9:25

Circle the odd numbers greater than 125:

126 123

131 117

138 129

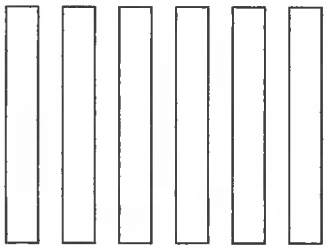

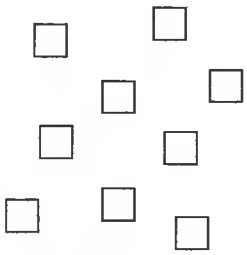

Tens: 6 Ones: 9

Shade three-fourths:

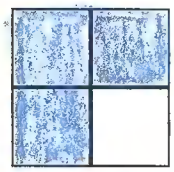

- Write the numbers from 141 to 150. Color the even numbers red.

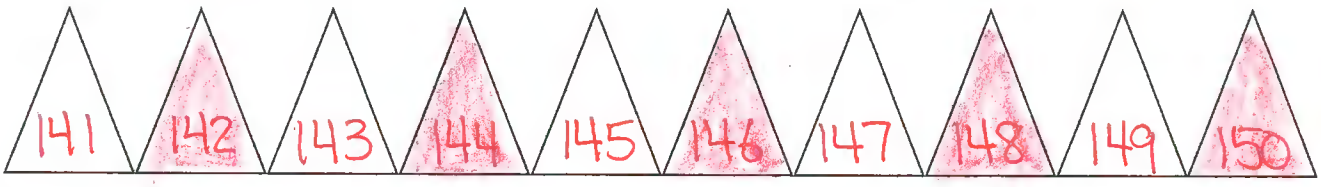

©2007, 2011EducationCreations

Name: _____ Score: _____

Morning Math

Today is: _____

Melody counted 53 penguins swimming in the pool in their cage at the zoo. Then, 13 more penguins jumped into the water. How many penguins are swimming in all? *Please circle the clue words.* Please write and solve this problem.

$$\begin{array}{r} 53 \\ +\ 13 \\ \hline 66 \end{array}$$

There are 66 penguins swimming in all.

Please follow all directions:

Please color to show:

- 3 kids like history.
- 12 kids like science.
- 6 kids like math.

Write a title for this graph: Favorite Subjects (varied)

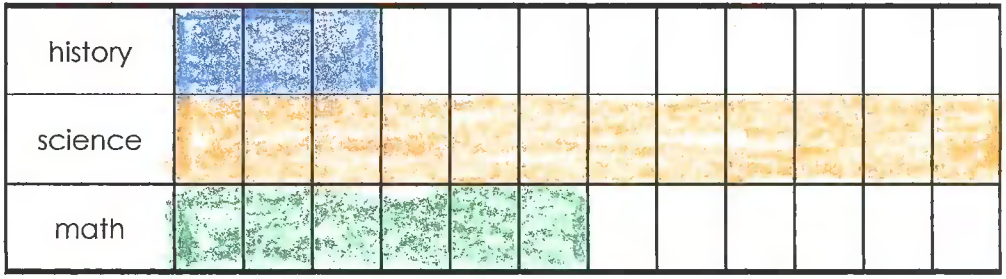

Please finish the pattern.

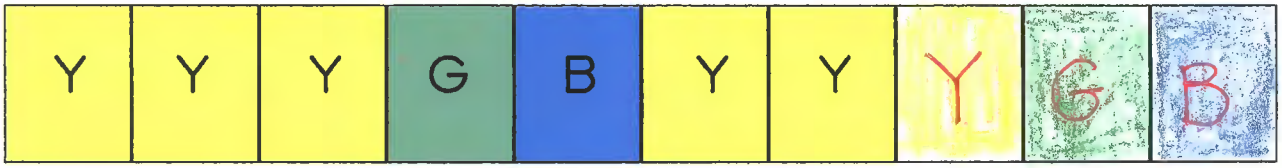

Please put these numbers in order from least to greatest.

125 136 129 133

125 129 133 136

$$\begin{array}{r} 6 \\ +\ 9 \\ \hline 15 \end{array} \qquad \begin{array}{r} {}^{1}5\cancel{6} \\ +\ 18 \\ \hline 74 \end{array} \qquad \begin{array}{r} 237 \\ +\ 432 \\ \hline 669 \end{array} \qquad \begin{array}{r} 96 \\ -\ 51 \\ \hline 45 \end{array}$$

©2007, 2011EducationCreations

Name: _____ Score: _____

Homework Math

Today is: _____

Brady had 15 dimes. He gave 7 dimes to his brother.
How many dimes does Brady have left?
Please circle the clue words.
Please write and solve this problem.

$$\begin{array}{r} 15 \\ -\ 7 \\ \hline 8 \end{array}$$

Brady has 8 dimes left. How much money is that? 80 ¢

Please follow all directions:

Please color to show:

- 11 kids like purple.
- 9 kids like red.
- 7 kids like green.

Write a title for this graph: Favorite Colors (varied)

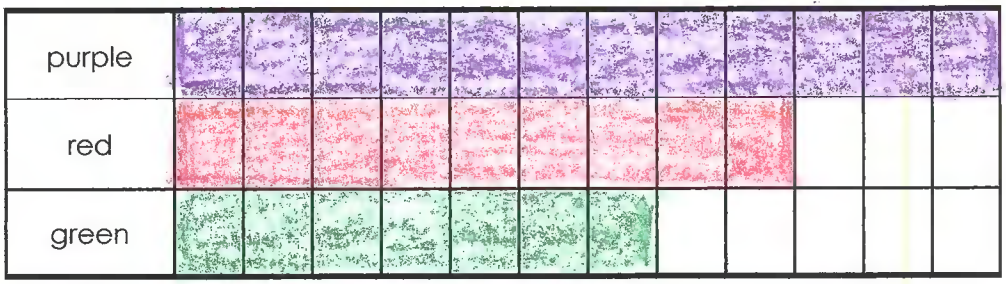

Please finish the pattern.

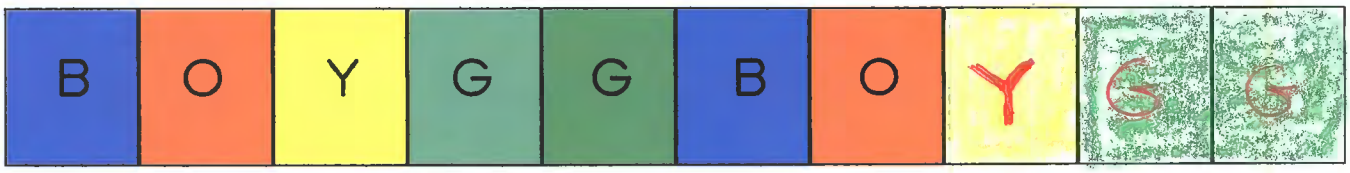

Please put these numbers in order from least to greatest.

119	108	112	110
108	110	112	119

$\begin{array}{r} 7 \\ +\ 7 \\ \hline 14 \end{array}$	$\begin{array}{r} {}^{1}65 \\ +\ 15 \\ \hline 80 \end{array}$	$\begin{array}{r} 353 \\ +\ 246 \\ \hline 599 \end{array}$	$\begin{array}{r} 86 \\ -\ 25 \\ \hline 61 \end{array}$

©2007, 2011EducationCreations

Name: _____ Score: _____

Morning Math

Today is: _____

How much?

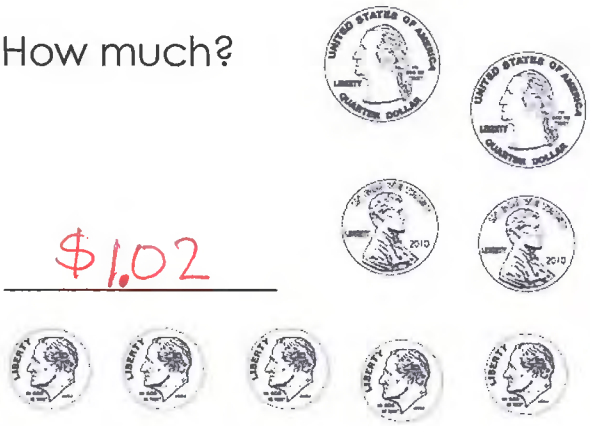

$1.02

How much will the bow and pencil cost in all?

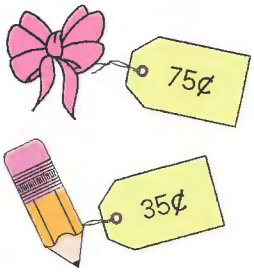

$$\begin{array}{r} 75¢ \\ +35¢ \\ \hline 110¢ \end{array}$$

or $1.10

Time:

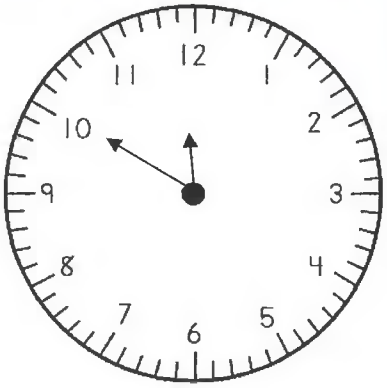

11:50

How many sides?

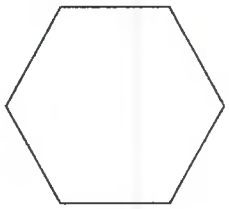

6

How many angles?

6

Measure the line to the nearest inch.

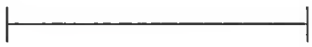

2 in.

How many dimes are in a half dollar?

5 dimes are in a half dollar.

- Write the numbers from 151 to 160. Color the odd numbers red.

151 152 153 154 155 156 157 158 159 160

©2007, 2011EducationCreations

Name: _____ Score: _____

Homework Math

Today is: _____

How much?

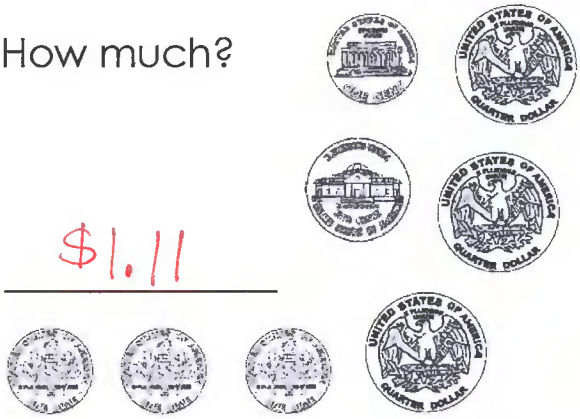

$1.11

How much will the fries and hot dog cost in all?

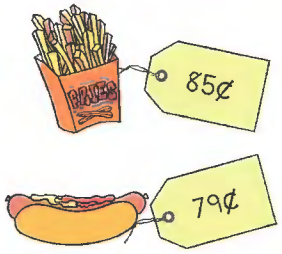

85¢
+79¢
164¢ or $1.64

Time:

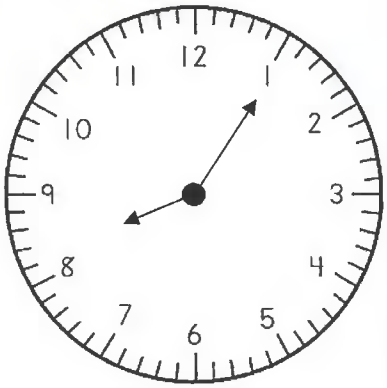

8:05

How many sides?

5

How many angles?

5

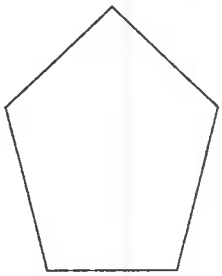

Draw an oval.

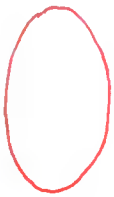

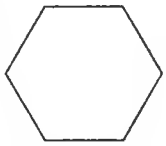

- pentagon
- hexagon
- octagon

This is a hexagon.

How many dimes are in a dollar?

10 dimes are in a dollar.

- Write the numbers from 151 to 160. Color the even numbers blue.

151 152 153 154 155 156 157 158 159 160

©2007, 2011EducationCreations