Name: _____ Score: _____

Morning Math

Today is: _____

Please finish:

23, 25, 27, _____ , _____ , _____ , _____ , _____ , _____ , _____

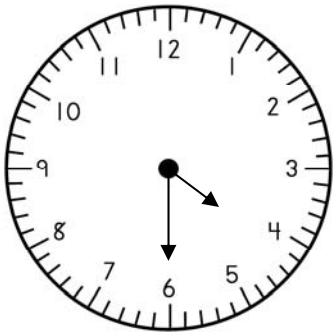

What is the time?

_____

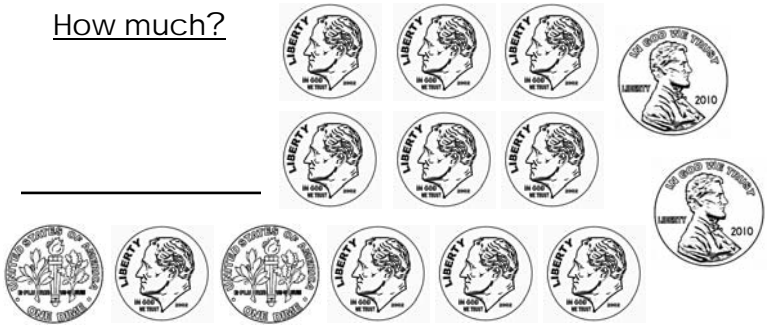

How much?

_____

Please measure the line to the nearest inch.

_____ in.

Please circle the greatest number.

273 254 225

Use >, <, or =.

24 ◯ 6 + 5 + 7 + 5

How many stars are to the left of the rectangle?

_____ ☆ ☆ ☆ ☆ ☆ ☆ ☆ ☆ ▯ ☆ ☆ ☆ ☆ ☆ ☆

Please solve.

49	274	85	546
+ 30	+ 225	− 24	− 124

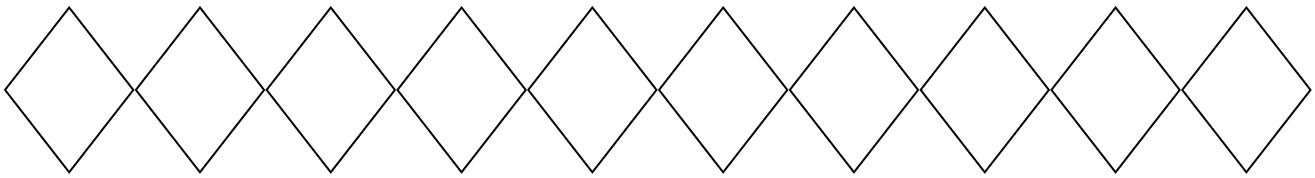

Please write the numbers from 101 to 110. Color the odd numbers yellow.

©2007,2011EducationCreations

Name: _____ Score: _____

Homework Math

Today is: _____

Please finish:

24, 26, 28, _____ , _____ , _____ , _____ , _____ , _____ , _____

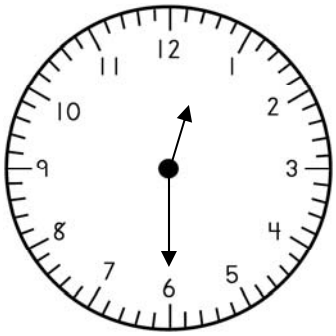

What is the time?

_____

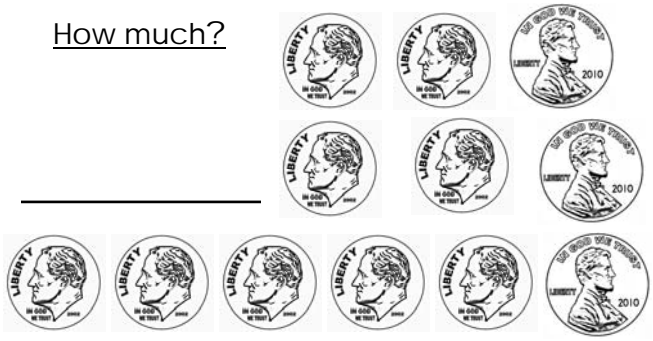

How much?

_____

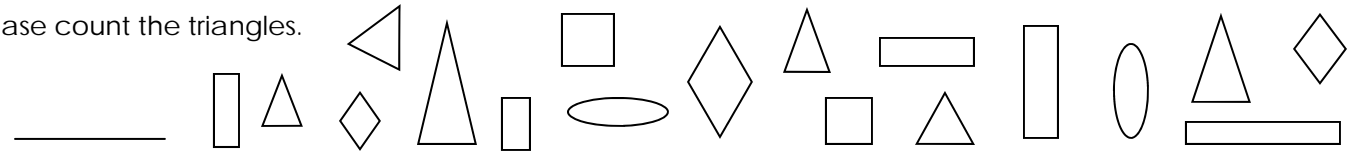

Please count the triangles.

_____

Please circle the greatest number.

158 161 165

Use >, <, or =.

19 ◯ 4 + 7 + 3 + 5

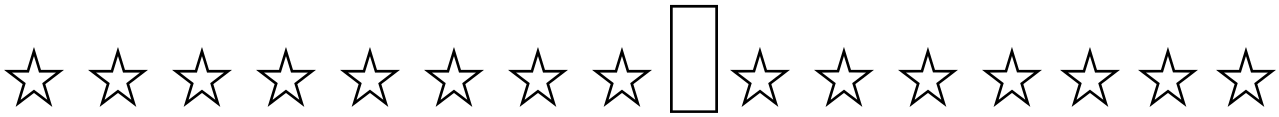

How many stars are to the right of the rectangle?

_____

Please solve.

33	165	57	487
+ 25	+ 521	− 15	− 232

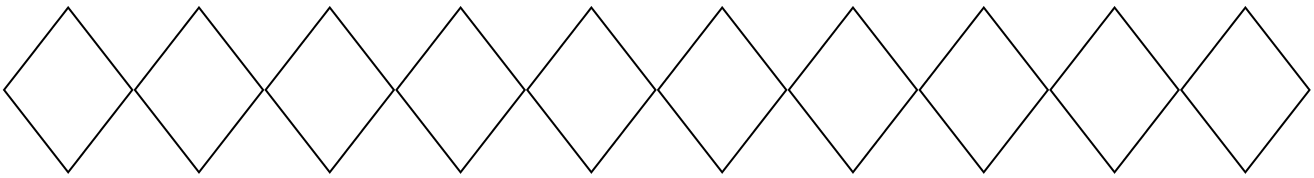

Please write the numbers from 101 to 110. Draw an X through the number that comes after 103.

©2007,2011EducationCreations

Name: _____ Score: _____

Morning Math

Today is: _____

Please finish:

29, 28, 27, _____ , _____ , _____ , _____ , _____ , _____ , _____

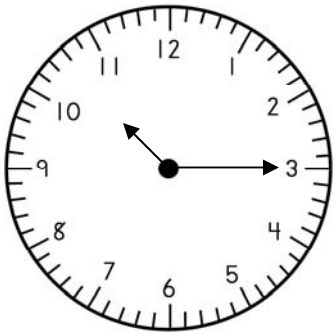

What is the time?

_____

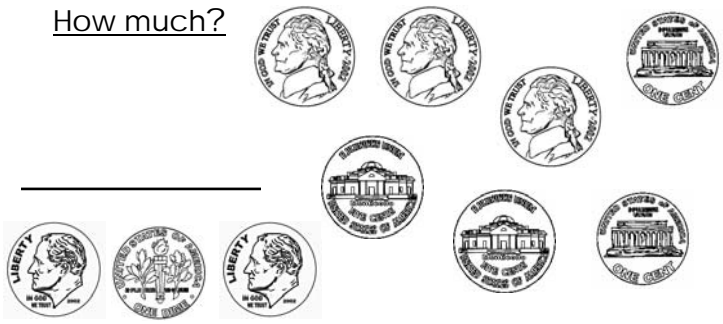

How much?

_____

Write the missing day of the week.

Monday, Tuesday, _____, Thursday, Friday, Saturday, Sunday

Please circle the odd number.

400 403

Use >, <, or =.

20 ◯ 5 + 5 + 6 + 5 − 3

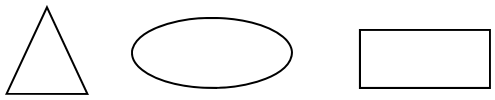

Please color the rectangle blue.

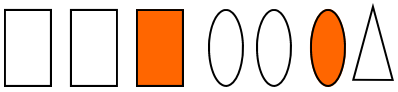

What comes next?

_____ _____

Please solve.

56	374	65	476
+ 13	+ 123	− 12	− 262

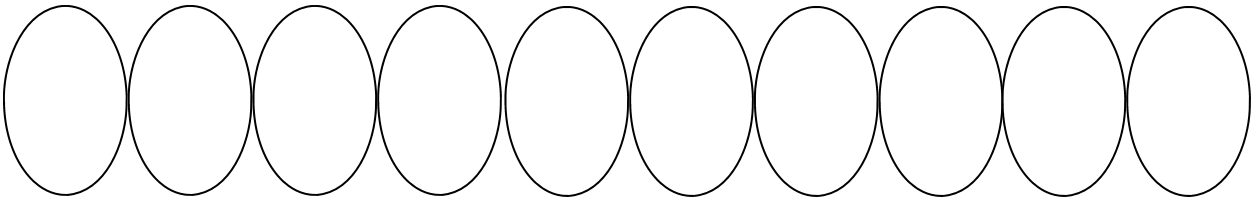

Please write the numbers from 111 to 120. Please color the even numbers red.

©2007,2011EducationCreations

Name: _____ Score: _____

Homework Math

Today is: _____

Please finish:

24, 23, 22, _____ , _____ , _____ , _____ , _____ , _____ , _____

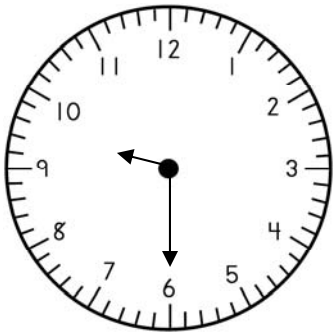

What is the time?

_____

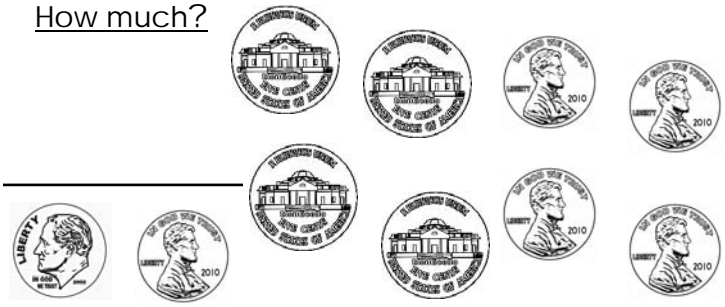

How much?

_____

Write the missing day of the week.

Monday, Tuesday, Wednesday, _____, Friday, Saturday, Sunday

Please circle the least number.

221 204 215

Use >, <, or =.

22 ◯ 6 + 6 + 6 + 6

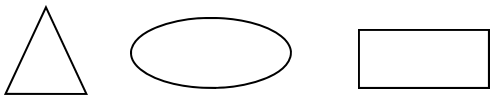

Please color the triangle red.

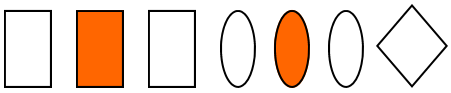

What comes next?

_____ _____

Please solve.

$$\begin{array}{r} 28 \\ +\ 21 \\ \hline \end{array} \qquad \begin{array}{r} 443 \\ +\ 316 \\ \hline \end{array} \qquad \begin{array}{r} 39 \\ -\ 12 \\ \hline \end{array} \qquad \begin{array}{r} 558 \\ -\ 145 \\ \hline \end{array}$$

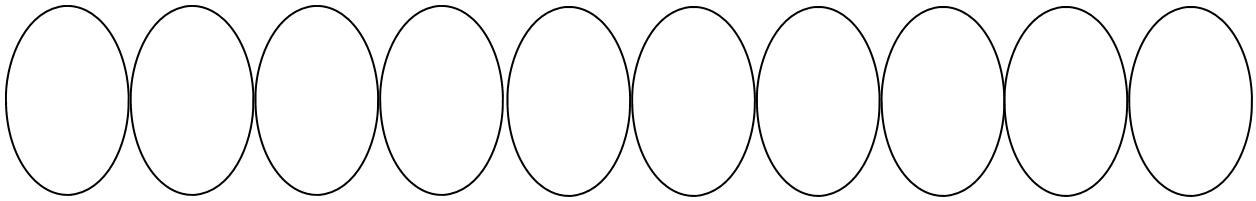

Please write the numbers from 111 to 120. Draw an X through the number that comes between 116 and 118.

©2007,2011EducationCreations

Name: _____ Score: _____

Morning Math

Today is: _____

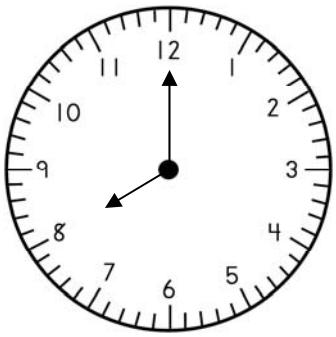

What is the time?

_____

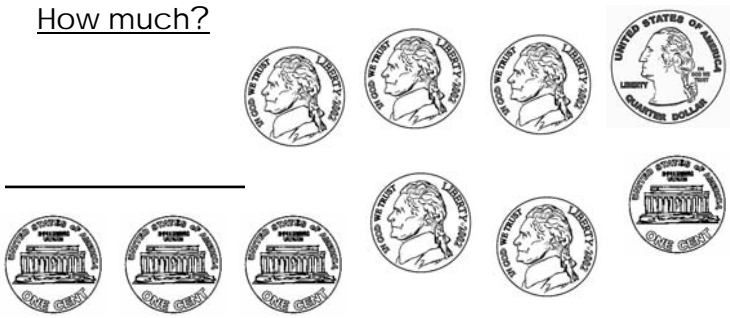

How much?

_____

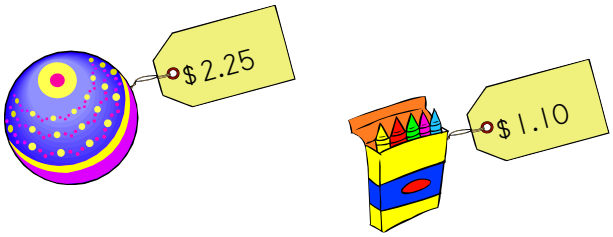

How much would the ball and crayons cost altogether?
Please write and solve the problem.

Please solve.

☐ + 8 = 14

Use >, <, or =.

16 ◯ 3 + 5 + 9 + 1 − 6

Please draw a rectangle.

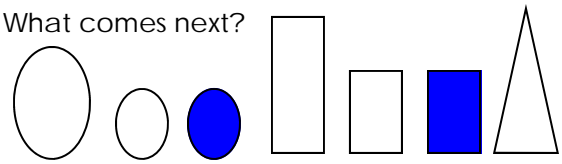

What comes next?

_____ _____

Please solve.

41	255	75	845
+ 17	+ 231	− 54	− 123

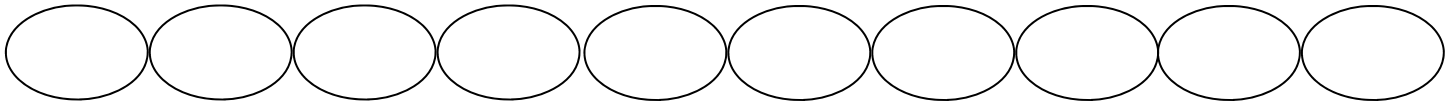

Please write the numbers from 121 to 130. Color the number that comes after 127 red.

©2007,2011EducationCreations

Name: _____ Score: _____

Homework Math

Today is: _____

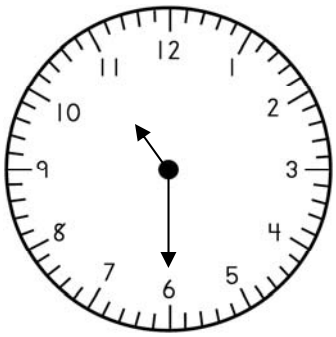

What is the time?

_____

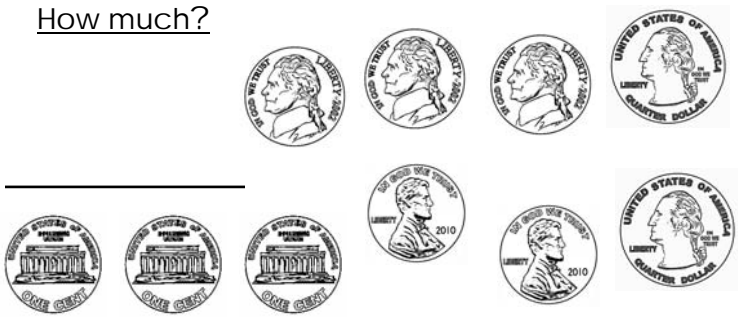

How much?

_____

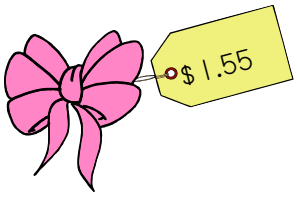

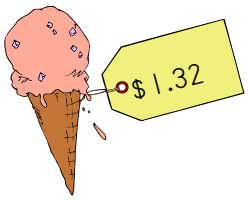

How much would the bow and ice cream cone cost in all?
Please write and solve the problem.

Please solve.

☐ + 7 = 12

Use >, <, or =.

18 ◯ 7 + 2 − 3 + 8 + 5

Please draw an oval.

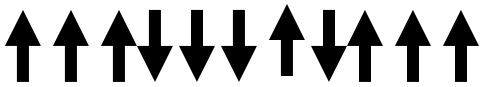

What comes next?

____ ____

Please solve.

73	637	77	458
+ 12	+ 211	− 26	− 127

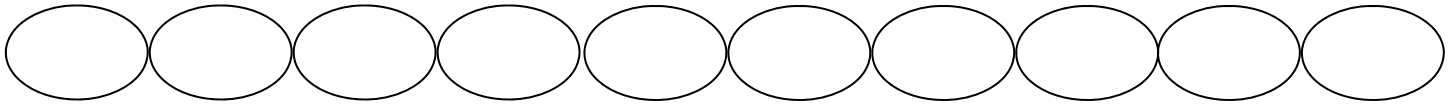

Please write the numbers from 121 to 130. Color the number that comes after 124 yellow.

©2007,2011EducationCreations

Name: _____ Score: _____

Morning Math

Today is: _____

There are 22 birds near the birdbath. 10 flew away.
How many are left by the birdbath?
Please circle the clue words.
Please write and solve this problem.

There are _____ birds left by the birdbath.

Please color to show:

- 9 kids like lemonade.
- 7 kids like cherry juice.
- 11 kids like grape juice.

lemonade												
cherry												
grape												

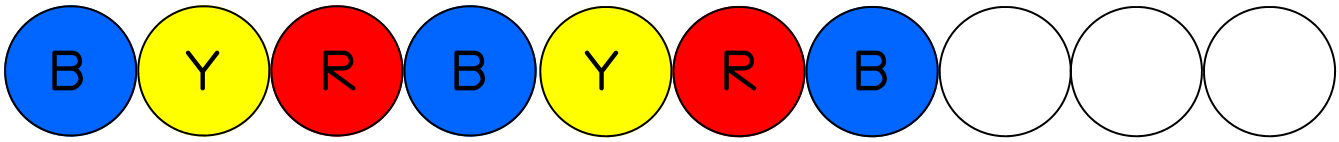

Please continue the pattern.

Please put these numbers in order from least to greatest.

75 70 67 72

_____ _____ _____ _____

9	56	12	55
+ 5	+ 23	- 5	- 32
_____	_____	_____	_____

©2007,2011EducationCreations

Name: _____ Score: _____

Homework Math

Today is: _____

There are 9 boys on the bus. 7 more boys get on the bus. How many boys are on the bus in all?
Please circle the clue words.
Please write and solve this problem.

There are _____ boys on the bus in all.

Please color to show:

- 7 kids like baseball.
- 12 kids like basketball.
- 8 kids like soccer.

baseball												
basketball												
soccer												

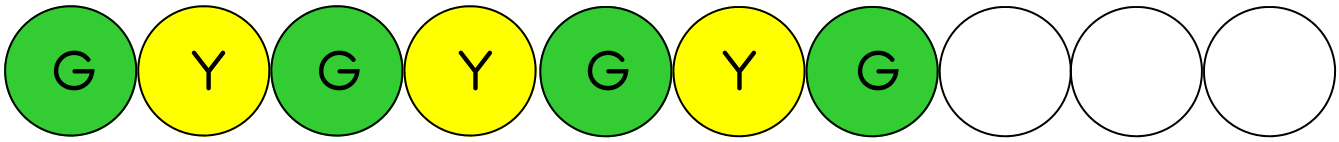

Please continue the pattern.

Please put these numbers in order from least to greatest.

65 60 68 63

_____ _____ _____ _____

8	68	11	69
+ 8	+ 21	- 7	- 36
_____	_____	_____	_____

©2007,2011EducationCreations

Name: _____ Score: _____

Morning Math

Today is: _____

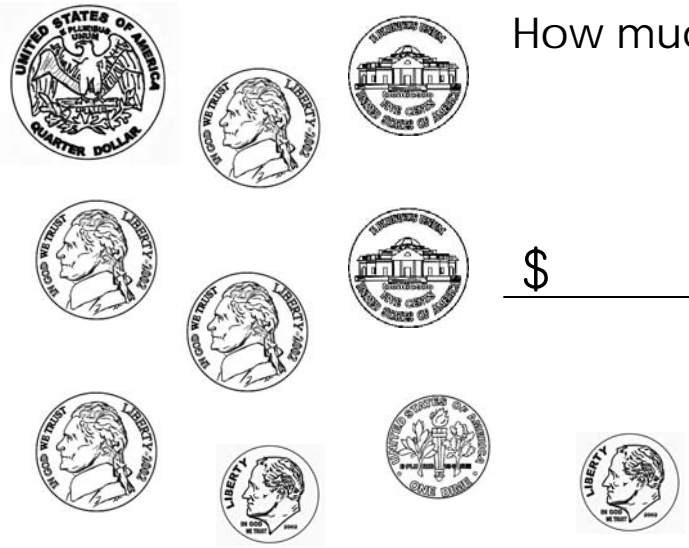

How much?

$ _____

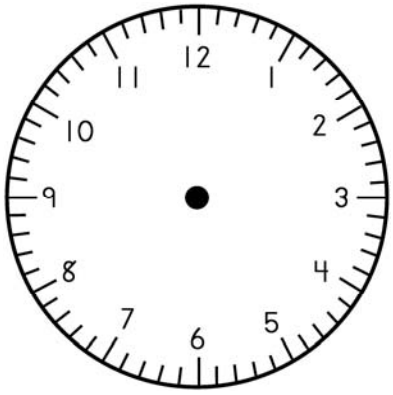

Draw the hands to show 7:00

Write two addition and two subtraction problems for the math fact family 3, 5, 8.

_____ _____

_____ _____

$\begin{array}{r} 9 \\ +\ 8 \\ \hline \end{array}$ $\begin{array}{r} 28 \\ +\ 41 \\ \hline \end{array}$	$\begin{array}{r} 11 \\ -\ 5 \\ \hline \end{array}$ $\begin{array}{r} 55 \\ -\ 32 \\ \hline \end{array}$

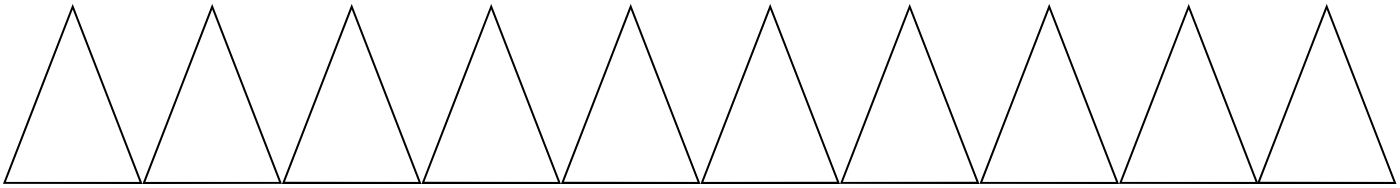

- Write the numbers from 121 to 130. Color the odd numbers green.

©2007,2011EducationCreations

Name: _____ Score: _____

Homework Math

Today is: _____

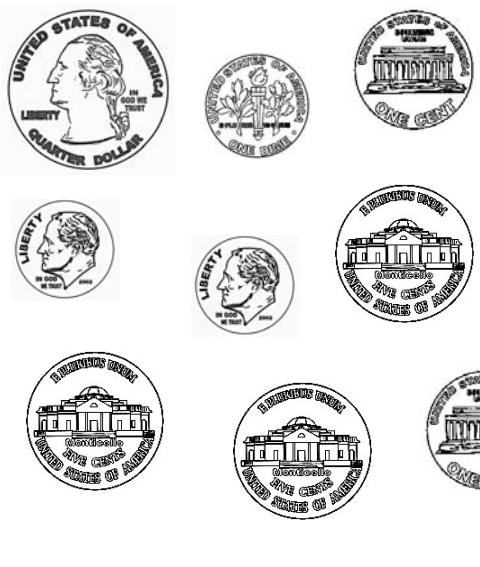

How much?

$ _____

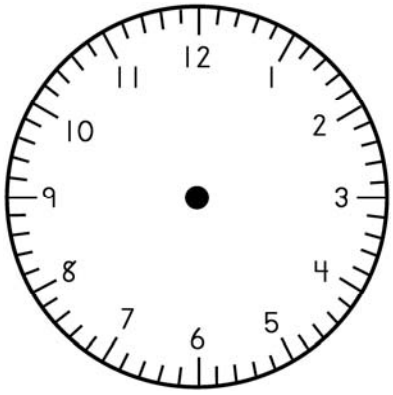

Draw the hands to show 6:30

Write two addition and two subtraction problems for the math fact family 2, 5, 7.

_____ _____

_____ _____

7	46	10	74
+ 6	+ 42	− 8	− 51

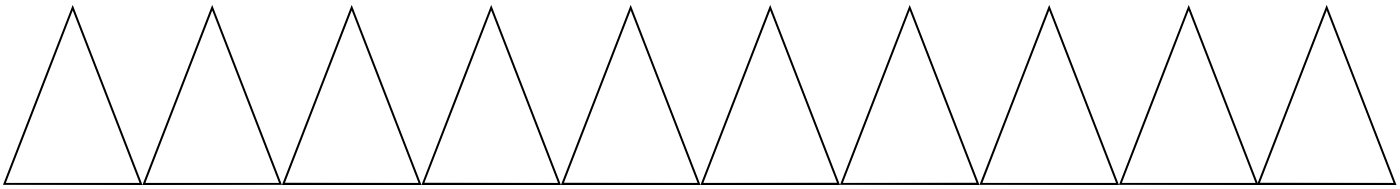

- Write the numbers from 121 to 130. Color the number that comes before 129 blue.

©2007,2011EducationCreations